


Apple and Worm Math


Name: _____




A math problem showing two red apples in white boxes, followed by a plus sign, three green cartoon worms in black boxes, an equals sign, and an empty square box for the answer.




A math problem showing three red apples in white boxes, followed by a plus sign, one green cartoon worm in a black box, an equals sign, and an empty square box for the answer.




A math problem showing four red apples in white boxes, followed by a plus sign, one green cartoon worm in a black box, an equals sign, and an empty square box for the answer.





A math problem showing two red apples in white boxes, followed by a plus sign, three green cartoon worms in black boxes, an equals sign, and an empty square box for the answer.





A math problem showing one red apple in a white box, followed by a plus sign, four green cartoon worms in black boxes, an equals sign, and an empty square box for the answer.


 + _____ = 4

 + _____ = 5

_____ +  = 6

_____ +  = 7

_____ +  = 8

_____ +  = 9

_____ +  = 10